Down on the Farm

Directions: Look at the pictures and numbers below. Write the number words.

6 six

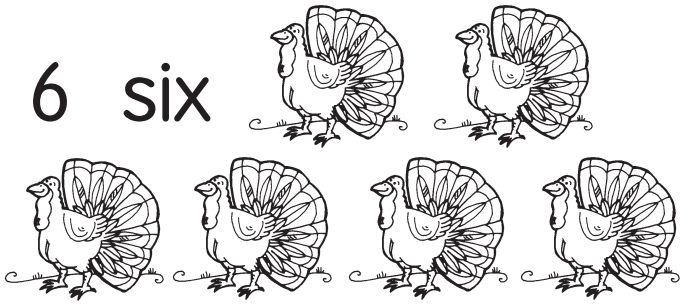

8 eight

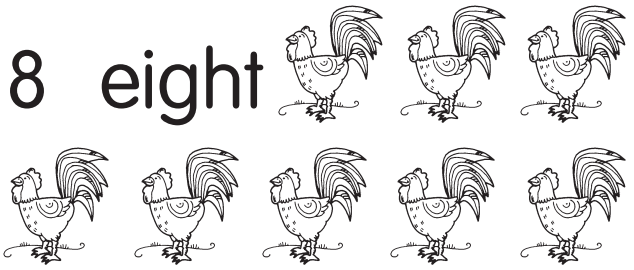

7 seven

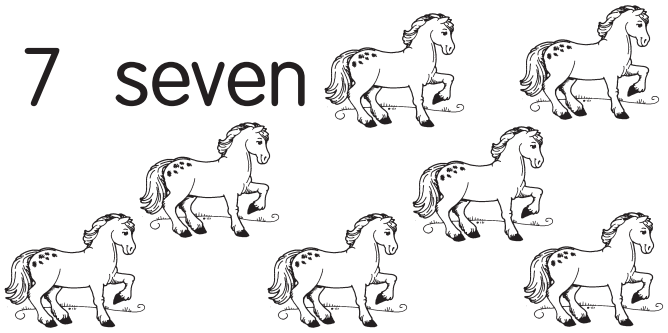

9 nine

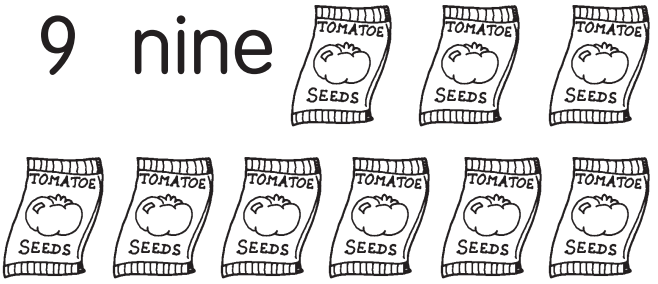

10 ten

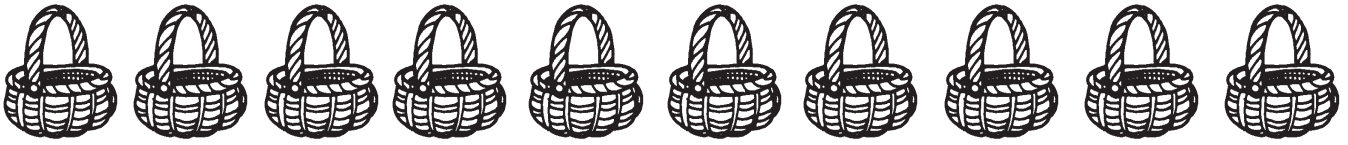

6 _____

8 _____

7 _____

9 _____

10 _____

Circles and Ovals

A **circle** ◯ is a round shape.

Trace the circles.

1.

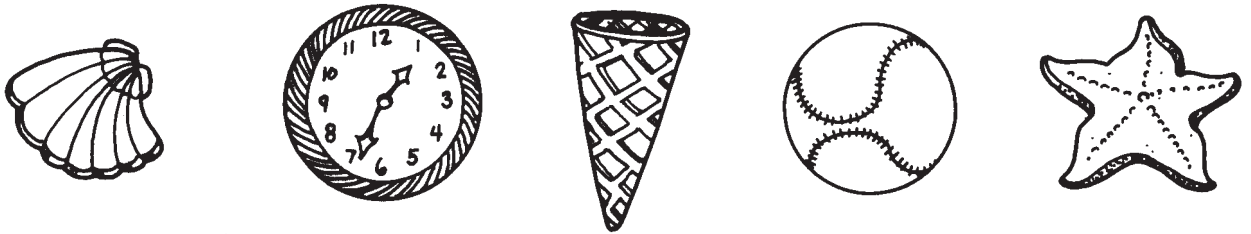

Color the objects that are in the shape of a circle. _____

2. Draw 5 circles of your own here. _____

An **oval** ⬭ is a round shape, but it is longer than a circle.

Trace the ovals.

3.

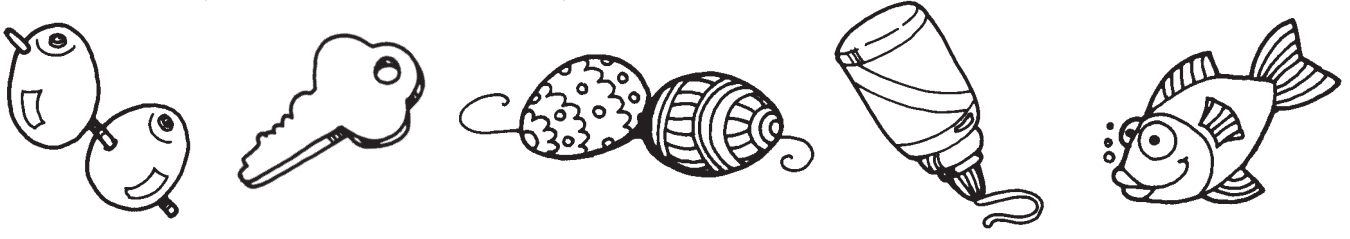

Color the objects that are in the shape of an oval. _____

4. Draw 5 ovals of your own here. _____

Which Holds More?

Directions: Look at each set of pictures. Circle the object that holds more liquid.

1.

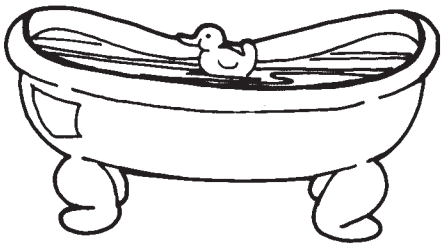

bathtub

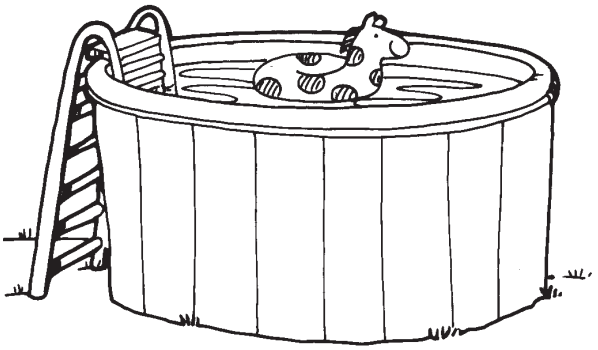

swimming pool

2.

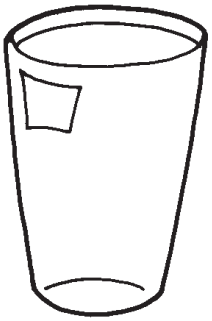

glass

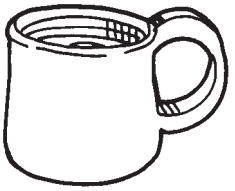

mug

3.

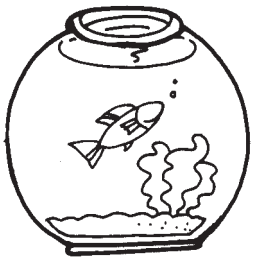

fishbowl

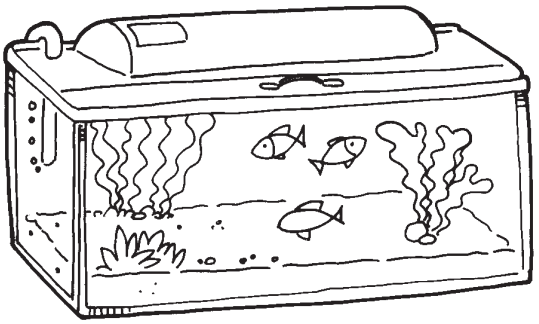

aquarium

4.

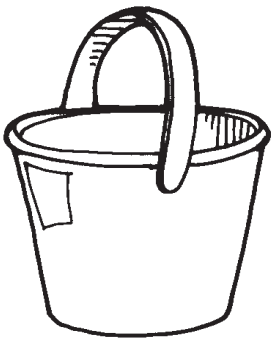

bucket

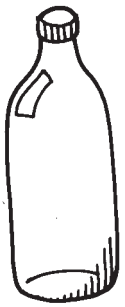

bottle

Nickels in a Piggy Bank

A **nickel** is worth five cents. 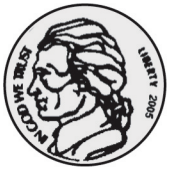 **1 nickel = 5¢**

Directions: Count the number of nickels in the piggy bank.
Hint: When counting the value of nickels, count by 5s. For example, 5 nickels = 25¢

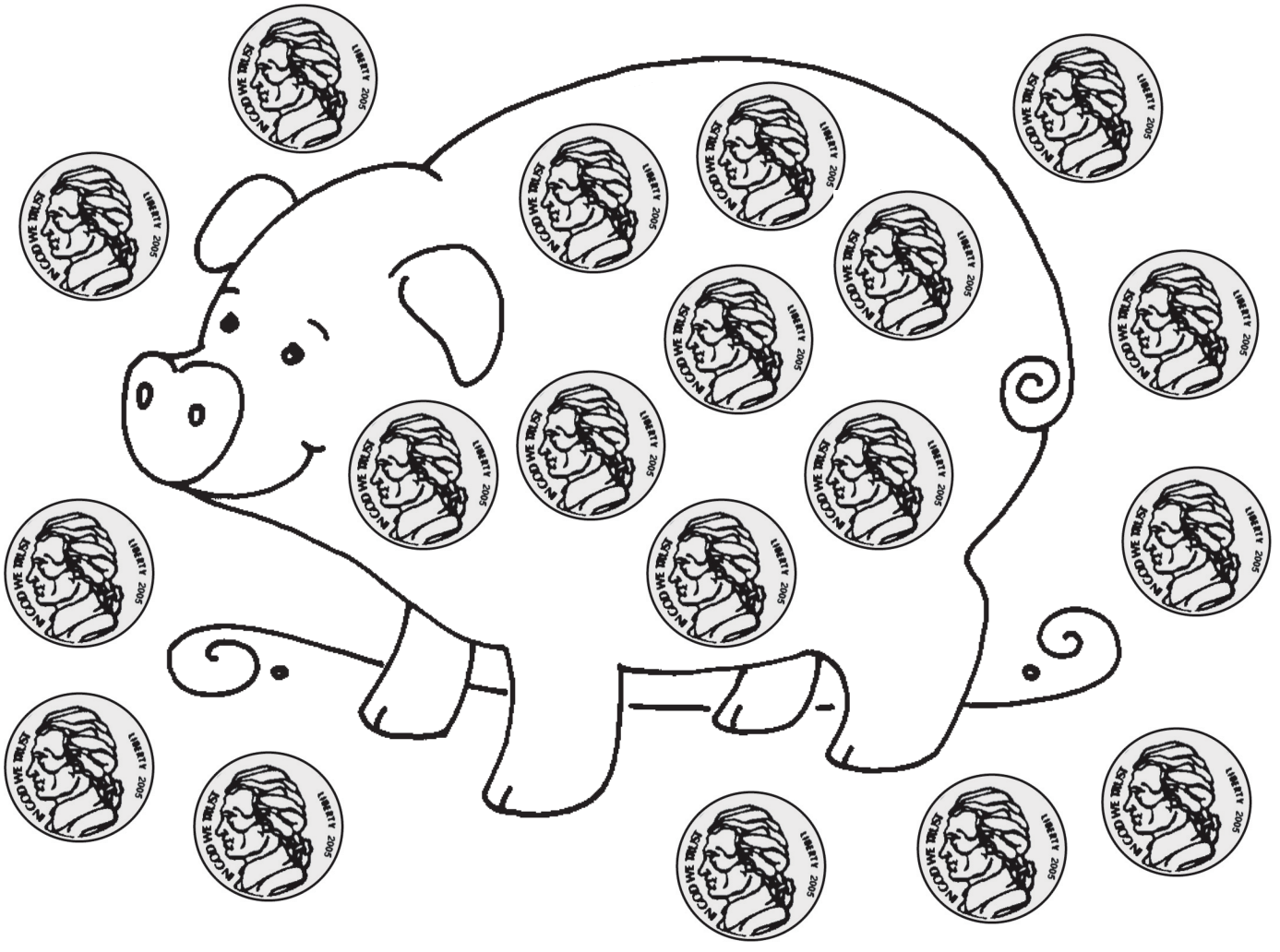

1. Number of nickels in the piggy bank: _____ = _____¢

2. Number of nickels on the page: _____ = _____¢